Comparing Fractions

Shade correctly and write <, > or = to compare the fractions.

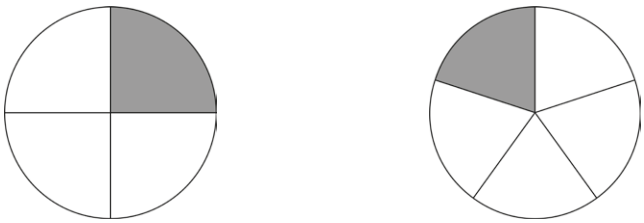

$\frac{1}{4}$ > $\frac{1}{5}$

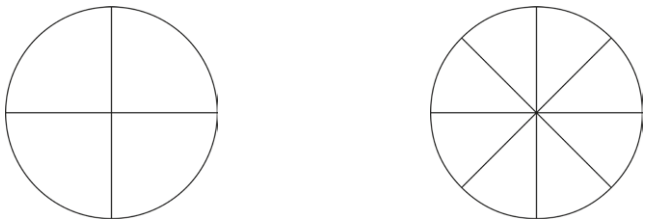

$\frac{2}{4}$ ☐ $\frac{6}{8}$

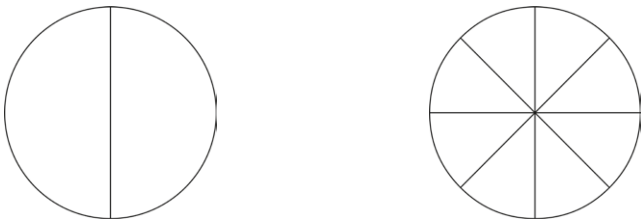

$\frac{1}{2}$ ☐ $\frac{5}{8}$

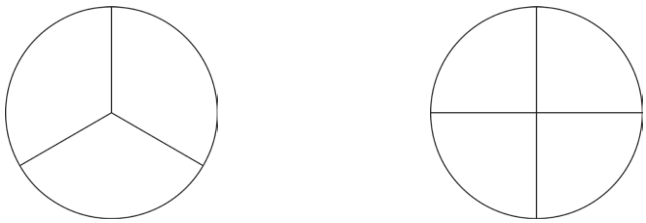

$\frac{2}{3}$ ☐ $\frac{2}{4}$

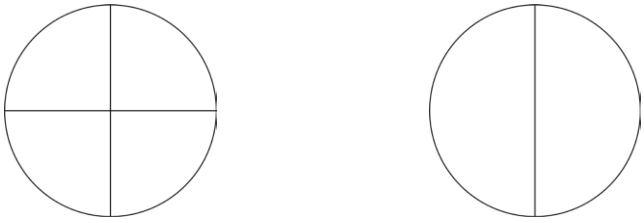

$\frac{2}{4}$ ☐ $\frac{1}{2}$

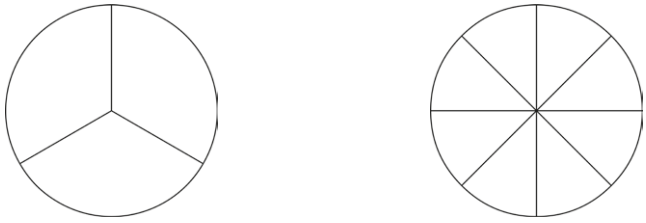

$\frac{1}{3}$ ☐ $\frac{3}{8}$

Comparing Fractions - Answers

Shade correctly and write <, > or = to compare the fractions.

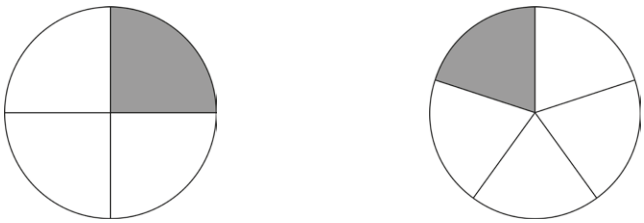

$\frac{1}{4}$ > $\frac{1}{5}$

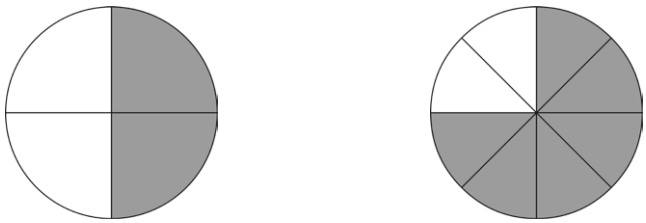

$\frac{2}{4}$ < $\frac{6}{8}$

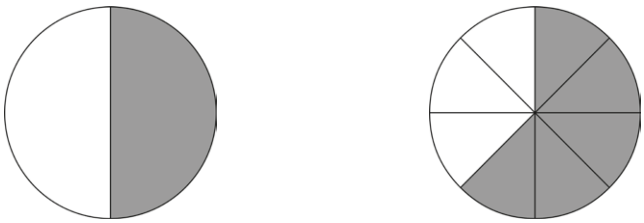

$\frac{1}{2}$ < $\frac{5}{8}$

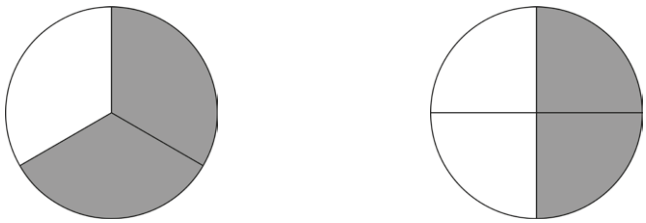

$\frac{2}{3}$ > $\frac{2}{4}$

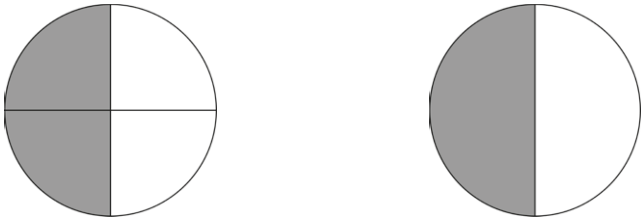

$\frac{2}{4}$ = $\frac{1}{2}$

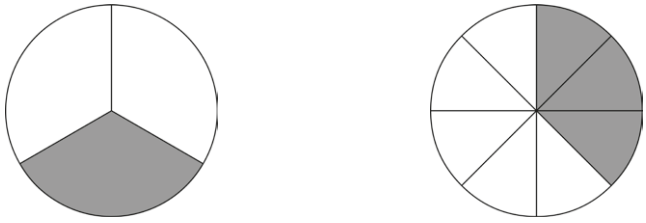

$\frac{1}{3}$ < $\frac{3}{8}$